TOPOGRAPHIC ANATOMY AND OPERATIVE SURGERY

WORKBOOK

Edited by
Professor S.S. Dydykin

In 2 parts

Part II

Ministry of Science and Higher Education of the Russian Federation

Recommended by the Coordination Council for the field of education «Healthcare and Medical Sciences» as a workbook for use in education that implement basic professional educational programs of higher education in the areas of specialty training 31.05.01 «General Medicine», 31.05.02 «Pediatrics»

Registration number of the review 036 dated December 19, 2019

Course _____ Group _____ Faculty _____

_____
(Full name of student)

_____
(Full name of teacher)

Moscow
«GEOTAR-Media»
PUBLISHING GROUP
2022

CONTENTS

13. TOPOGRAPHIC ANATOMY OF THE ANTEROLATERAL ABDOMINAL WALL 8
14. TOPOGRAPHIC ANATOMY AND OPERATIVE SURGERY OF FEMORAL HERNIA AND HERNIAS OF THE ANTEROLATERAL ABDOMEN WALL 13
15. TOPOGRAPHICAL ANATOMY OF THE SUPERIOR COMPARTMENT OF THE ABDOMINAL CAVITY 26
16. TOPOGRAPHICAL ANATOMY OF THE INFERIOR COMPARTMENT OF THE ABDOMINAL CAVITY 36
17. OPERATIONS ON THE STOMACH, LIVER, GALLBLADDER, SPLEEN AND PANCREAS 42
18. INTESTINAL SUTURES 53
19. SURGERY OF THE SMALL AND LARGE INTESTINE 57
20. TOPOGRAPHICAL ANATOMY AND OPERATIVE SURGERY OF THE LUMBAR REGION AND RETROPERITONEAL SPACE 63
21. TOPOGRAPHIC ANATOMY OF LESSER PELVIS AND PERINEUM 73
22. OPERATIVE SURGERY OF PELVIS AND PERINEUM 86
23. TOPOGRAPHIC ANATOMY AND OPERATIVE SURGERY OF THE CHEST 97
24. TOPOGRAPHIC ANATOMY AND OPERATIVE SURGERY OF MEDIASTINUM 110

13. TOPOGRAPHIC ANATOMY OF THE ANTEROLATERAL ABDOMINAL WALL

Topics of the lesson: Surface limits and landmarks of the anterolateral abdominal wall, regions of the abdomen. Projections of the peritoneal and retroperitoneal organs on the anterolateral abdominal wall. Structure of the anterolateral abdominal wall in the medial and lateral regions, blood supply, innervation, venous and lymphatic drainage, portocaval and cava-caval anastomoses, their practical meaning. Weak places, structure of the white abdominal line, umbilical ring, semilunar line. Inguinal region, inguinal triangle, inguinal canal and its content in men and women, inguinal space and its practical meaning. Structure of the spermatic cord. Topographic anatomy of the internal surface of the anterolateral abdominal wall, folds and recesses of the parietal peritoneum, their practical meaning. Congenital defects of the anterolateral abdominal wall: umbilical fistula, umbilical canal hernia (omphalocele).

13.1.

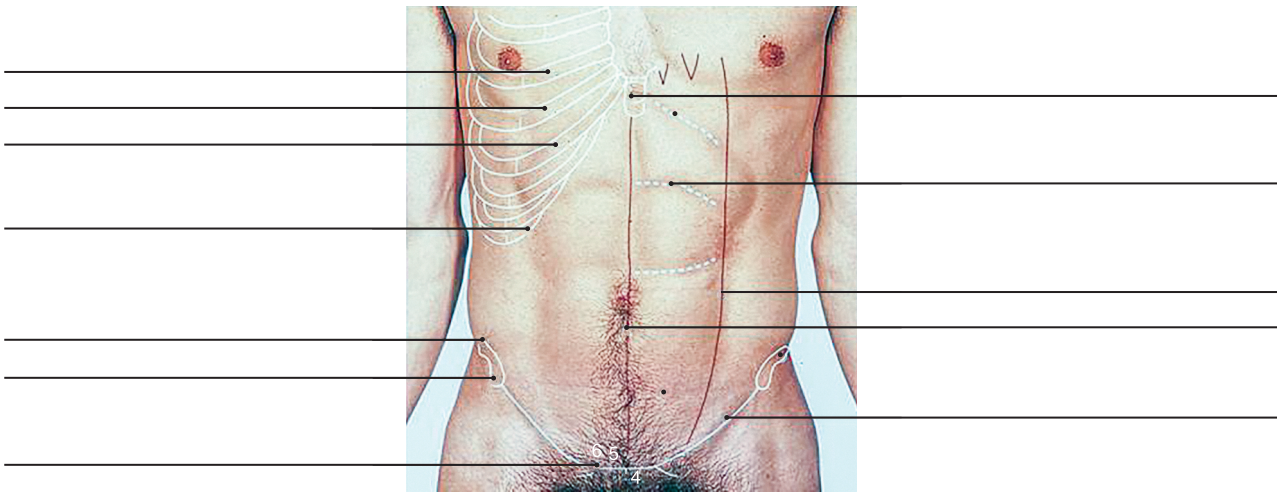

Fig. 13.1. Surface landmarks of the anterolateral abdominal wall

Sign the names of the landmarks in the Fig. 13.1, draw the surface limits of the anterolateral abdominal wall.

13.2.

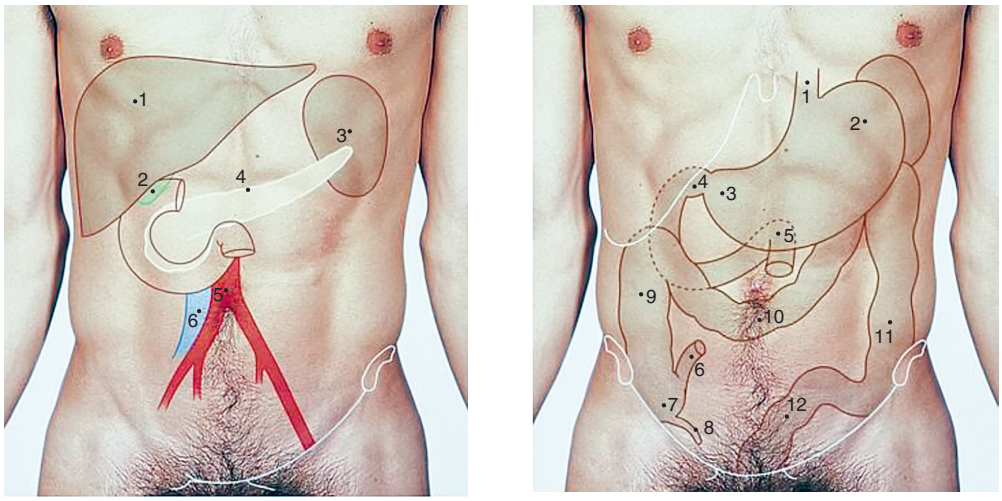

Fig. 13.2. Regions of the anterolateral abdominal wall and holotopy of the abdominal organs.

In the Fig. 13.2, draw the limits of the 9 regions of the anterolateral abdominal wall and sign their English and Latin names. Complete the table about holotopy of the abdominal organs.

Region 1 — *Regio hypochondrica dextra*	Region 2 —	Region 3 —
Organs: *The right lobe of the liver* — — — — — — —	Organs: — — — — — —	Organs: — — — — — —
Region 4 —	Region 5 —	Region 6 — *Regio abdominalis lateralis sinistra*

Organs: – – – – – –	Organs: – – – – – –	Organs: – – – – – –
Region 7 —	Region 8 —	Region 9 —
Organs: – – – – – –	Organs: – – – – – –	Organs: – – – – – –

13.3.

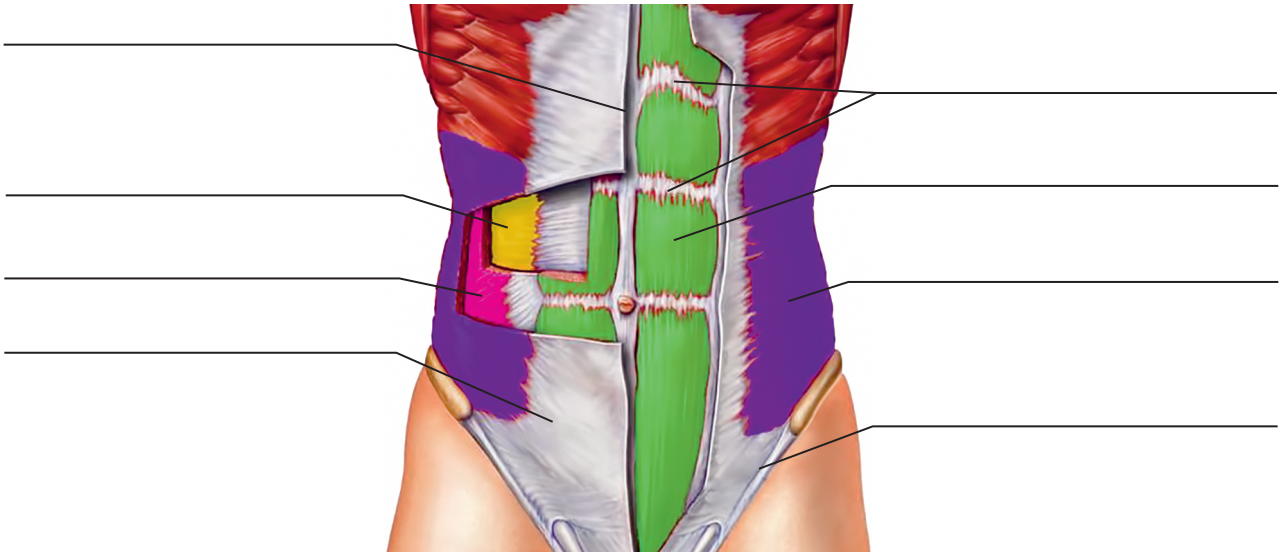

Fig. 13.3. Muscles of the anterolateral abdominal wall

Sign the English and Latin names of the muscles that are indicated on the Fig. 13.3.

13.4.

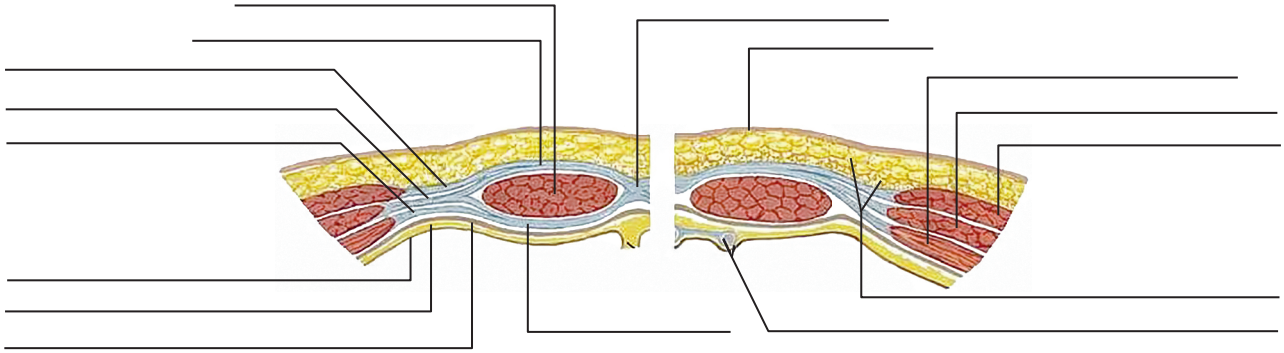

Fig. 13.4. Cross section of the anterolateral abdominal wall

Sign the English and Latin names of the layers that construct the rectus sheath above and below the umbilicus using the Fig. 13.4. Choose the image that illustrates structure of the rectus sheath above umbilicus and the image that illustrates structure of the rectus sheath below the umbilicus.

A. _____ B. _____

13.5. Sign the English and Latin names of the arteries that supply the anterolateral abdominal wall using the Fig. 13.5. Write the names of the major arteries:

1) _____

2) _____

3) _____

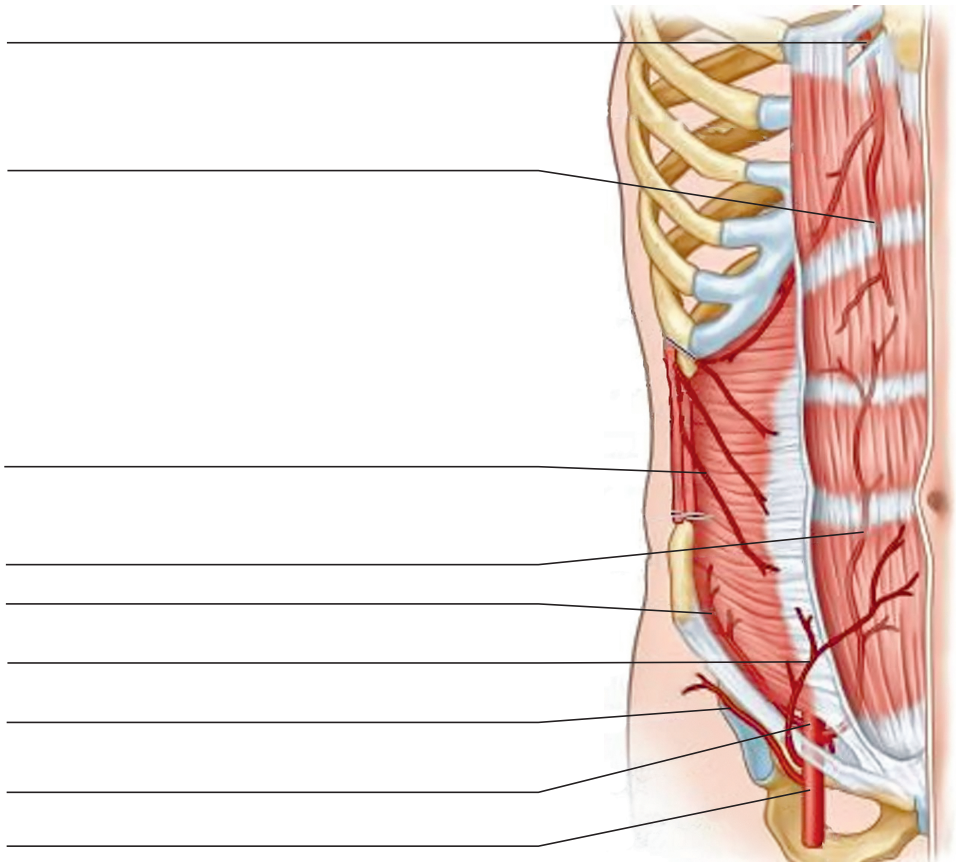

Fig. 13.5. Arterial supply to anterolateral abdominal wall

13.6.

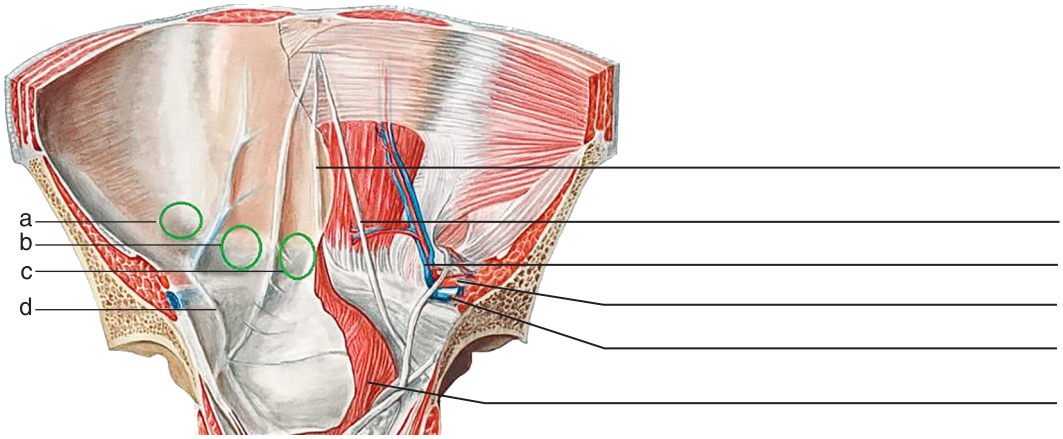

Fig. 13.6. Folds and recesses of the anterolateral abdominal wall

Sign the English and Latin names of the anatomic structures of the internal surface of the anterolateral abdominal wall using the Fig. 13.6. Answer the questions.

a. _____

b. _____

c. _____

d. _____

The deep inguinal ring corresponds to _____

_____

The superficial inguinal ring corresponds to _____

_____

13.7.

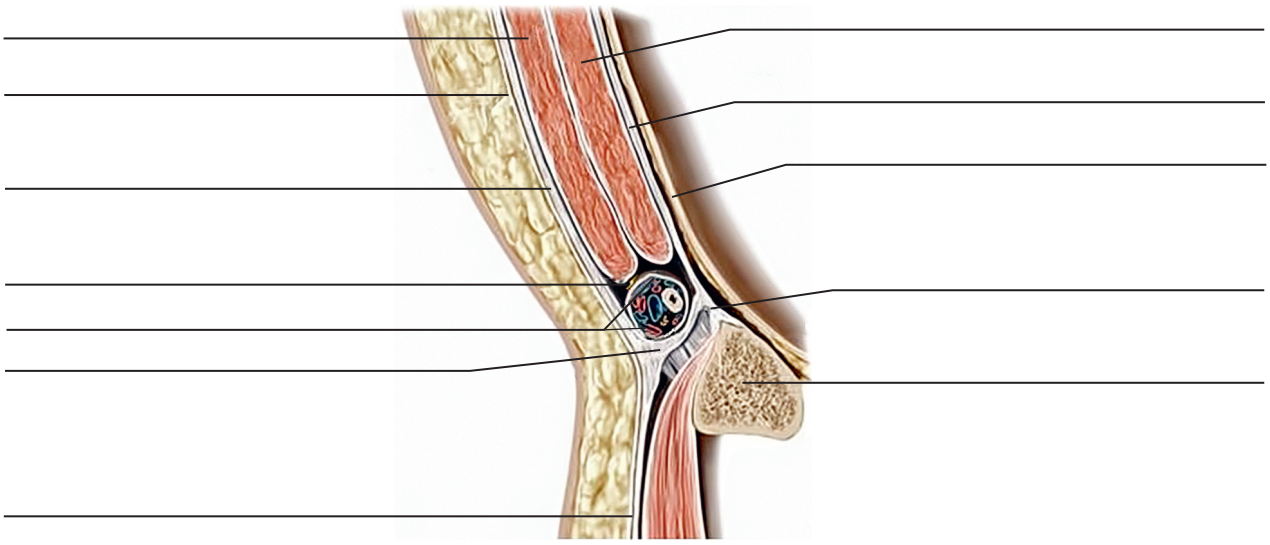

Fig. 13.7. Inguinal canal topography

Name the anatomical elements forming the inguinal canal in English and Latin using the Fig. 13.7. What structures form the superior, inferior, anterior and posterior walls of the canal?

The superior wall: _____

_____

The inferior wall: _____

_____

The anterior wall: _____

_____

The posterior wall: _____

_____

The content of the canal in males _____

_____

The content of the canal in females _____

_____

13.8.

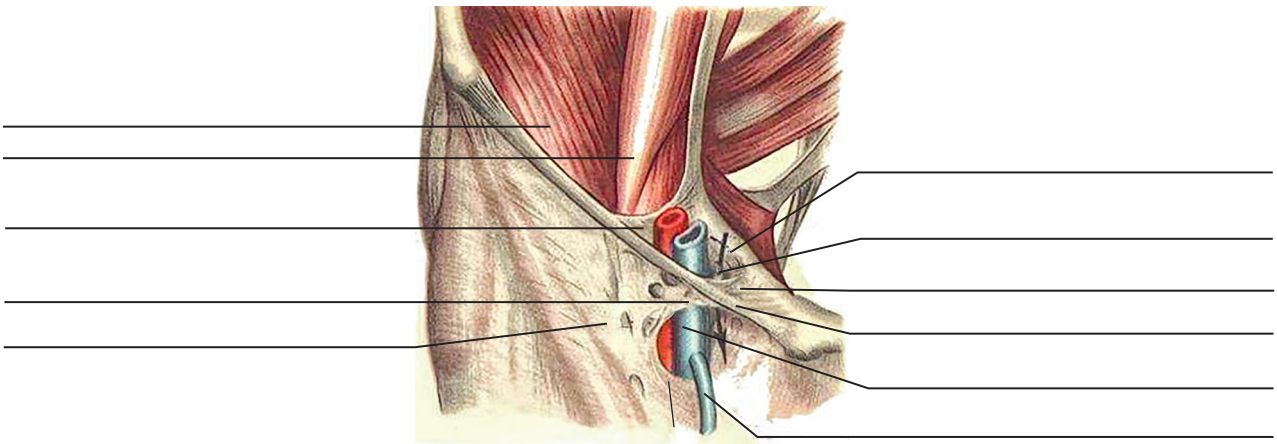

Fig. 13.8. Topography of the femoral canal

Sign the names of the anatomical structures involved in the formation of the femoral canal in the English and Latin, using Fig. 13.8. Specify, what structures form the deep and the superficial femoral ring and canal walls.

13.9. Explain the situation happened in this clinical case.

During the operational access to an inguinal hernia at the time of dissection of **subcutaneous adipose tissue**, arterial bleeding began. What artery was damaged?

_____

_____

14. TOPOGRAPHIC ANATOMY AND OPERATIVE SURGERY OF FEMORAL HERNIA AND HERNIAS OF THE ANTEROLATERAL ABDOMEN WALL

Topics of the lesson: Definition, classification, causes of external abdominal hernia. Hernia elements. Hernia classification. Surgical anatomy of hernia of the white line of the abdomen, umbilical, external oblique, straight, sliding congenital inguinal and femoral hernia. Postoperative hernia. Hernia repair: main stages, methods of inguinal hernioplasty (according to Bassini, Spasokukotsky, Girard, Kimbarovsky suture), umbilical hernioplasty (according to Lekser, Mayo, Sapezhko), abdominal white line hernia with own tissues and grafts. Features of operation technique for congenital, sliding, strangulated and postoperative hernia. Laparoscopic methods of inguinal hernioplasty. Features of hernia repair in children. Methods of the femoral hernioplasty.

14.1.

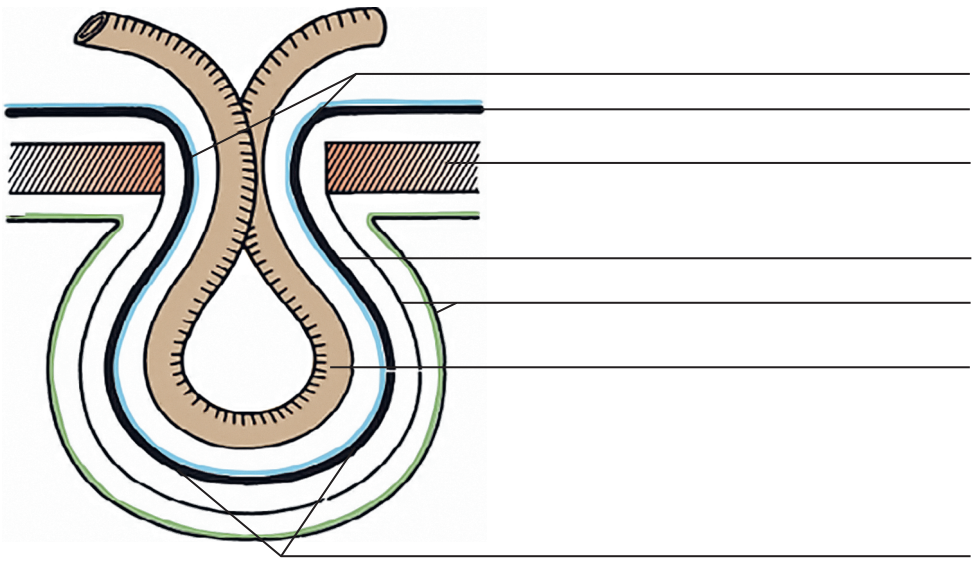

Fig. 14.1. Hernia elements

Give the definition of a hernia and sign its elements shown in Fig. 14.1.

Hernia of the anterolateral abdomen wall is — _____

_____

_____

_____

_____

_____

_____

14.2.

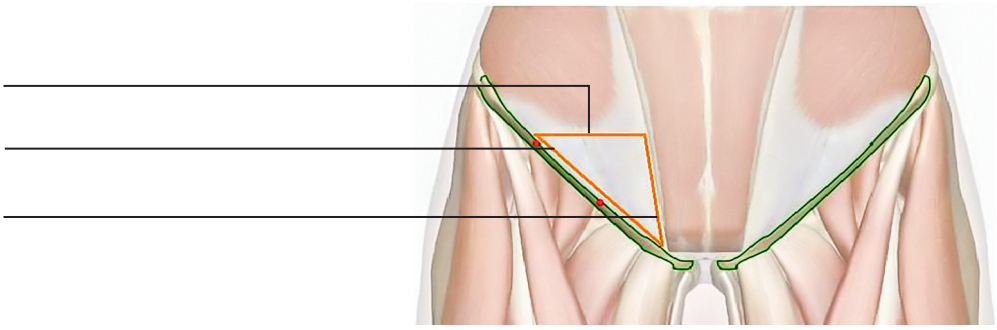

Fig. 14.2. Inguinal triangle

Using Fig. 14.2, name the borders of the inguinal triangle.

14.3.

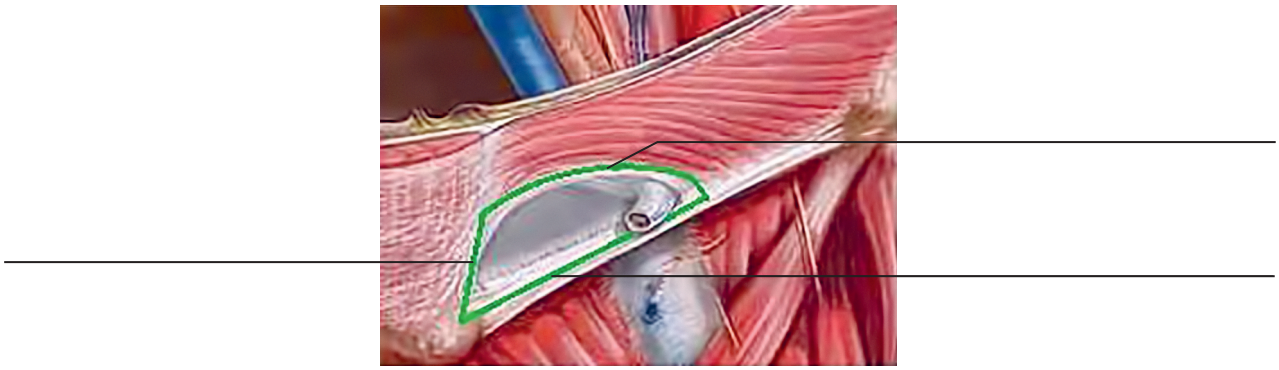

Fig. 14.3. Inguinal triangle

Using Fig. 14.3, name the walls of the inguinal space.

14.4.

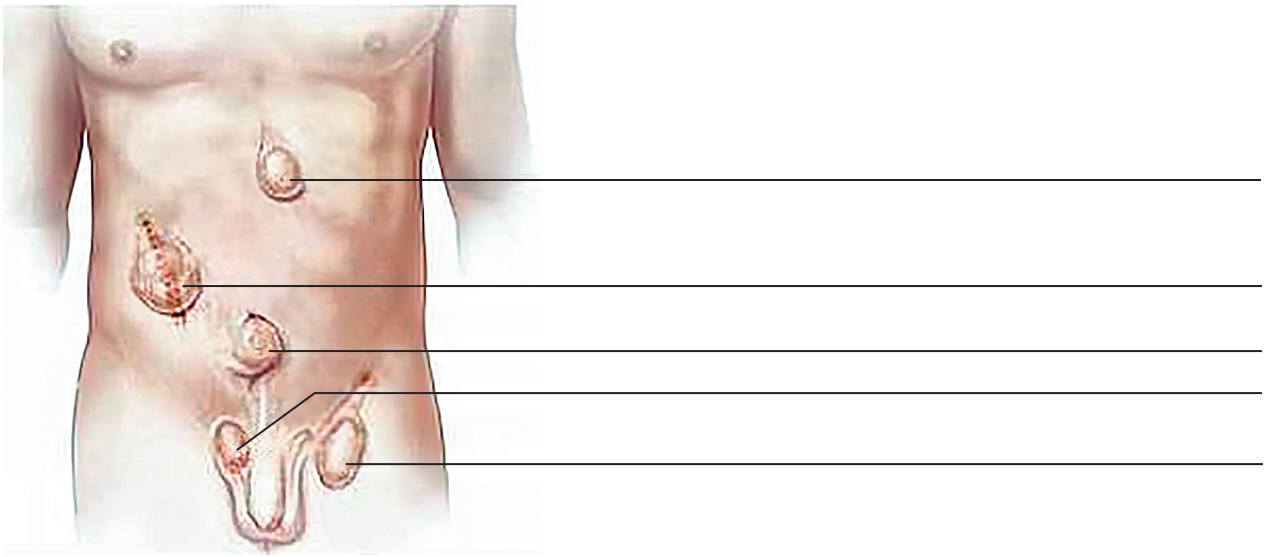

Fig. 14.4. Hernias of anterolateral abdominal wall

Fill the table «Anatomical classification of hernias». Sign the types of hernias shown in Fig. 14.4.

ANATOMICAL CLASSIFICATION OF HERNIAS	
EXTERNAL HERNIAS	INTERNAL HERNIAS

14.5.

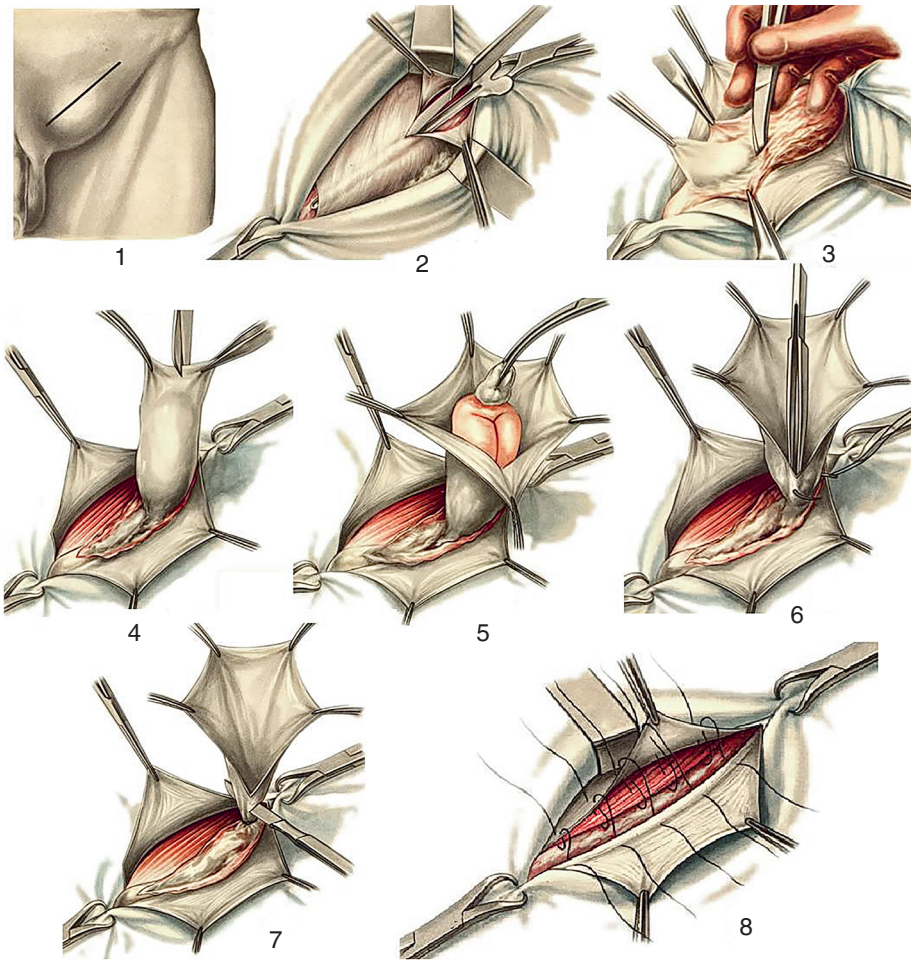

Fig. 14.5. Stages of hernioplasty

Write the stages of hernioplasty, using Fig. 14.5.

1. _____

2. _____

3. _____

4. _____

5. _____

6. _____

7. _____

8. _____

14.6.

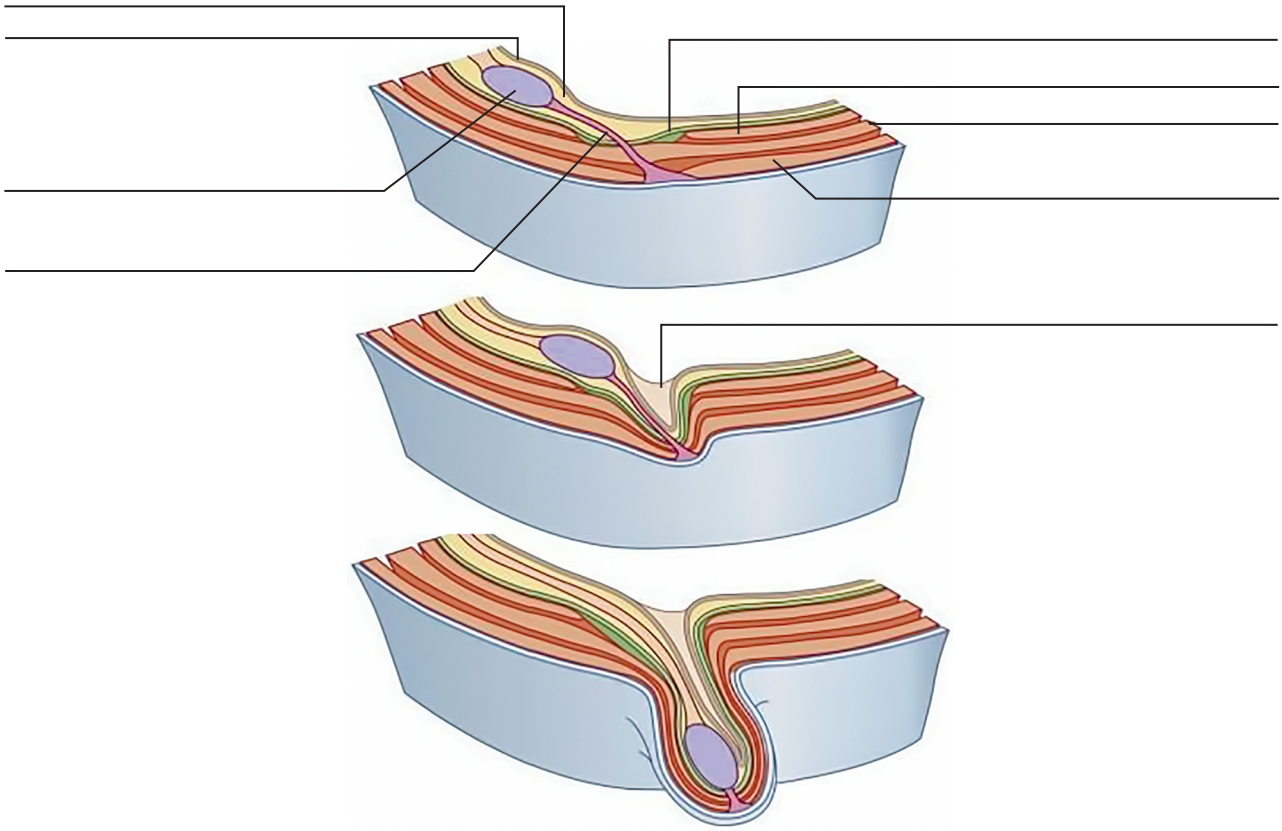

Fig. 14.6. Formation of testicular tunics

Guided by **Fig. 14.6**, name the testicular tunics and the layers of the anterolateral abdominal wall that form them.

№	LAYERS OF THE ANTEROLATERAL WALL OF THE ABDOMEN	TESTICULAR TUNICS
1		
2		
3		
4		
5		
6		
7		

14.7.

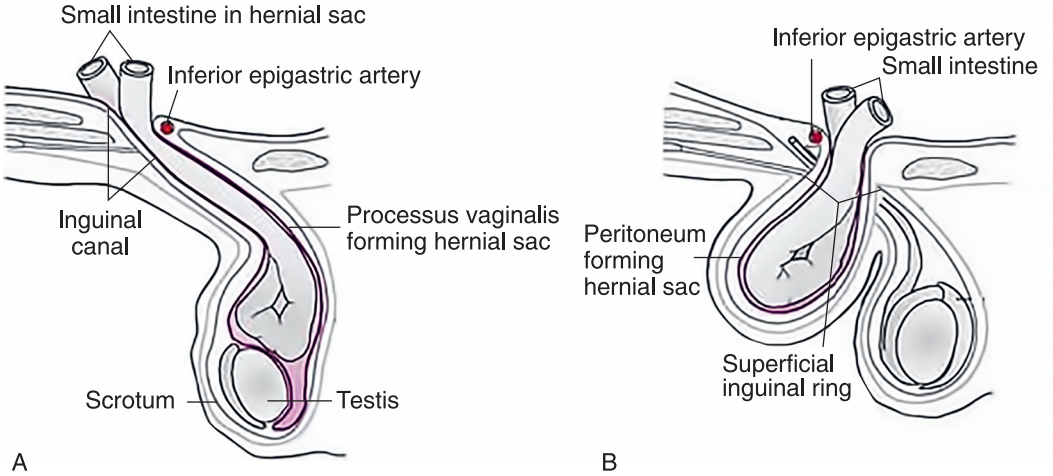

Fig. 14.7. The pattern of A — indirect and B — direct inguinal hernia formation

Using Fig. 14.7, write the distinctive features of indirect and direct inguinal hernias in the table.

FEATURE	INDIRECT INGUINAL HERNIA	DIRECT INGUINAL HERNIA
Exit point		
Relation to the spermatic cord		
Opportunity to descend into scrotum		
Hernias bag relation to the inferior epigastric vessels		

14.8.

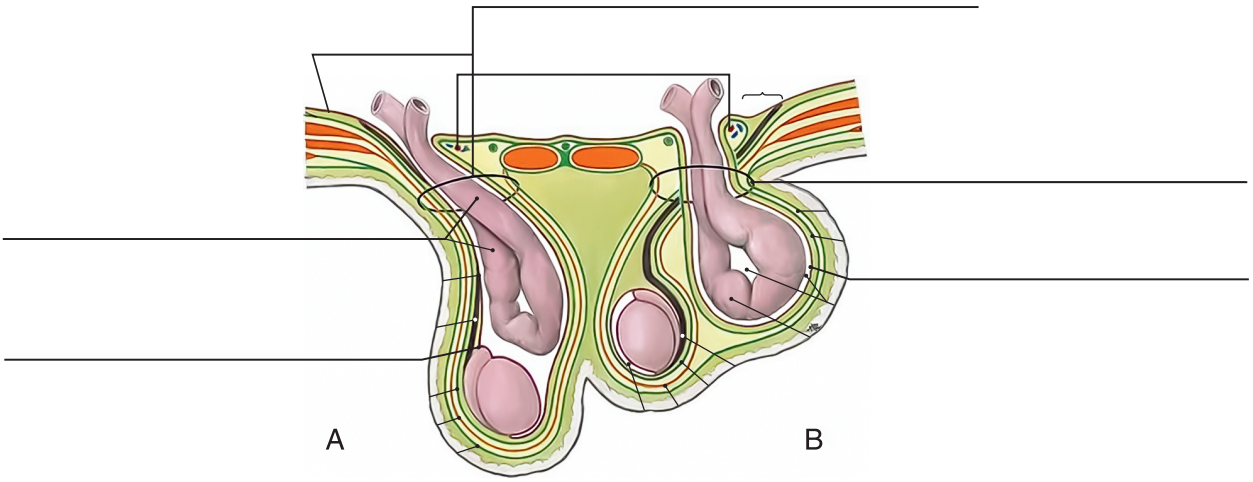

Fig. 14.8. Distinctive peculiarities of congenital and non-congenital inguinal hernia

Guided by Fig. 14.8, put the names of the anatomical elements involved in the formation of congenital (a) and non-congenital (b) inguinal hernia and explain their different.

PECULIARITIES OF THE CONGENITAL AND NON-CONGENITAL INGUINAL HERNIA	
CONGENITAL	NON-CONGENITAL

14.9.

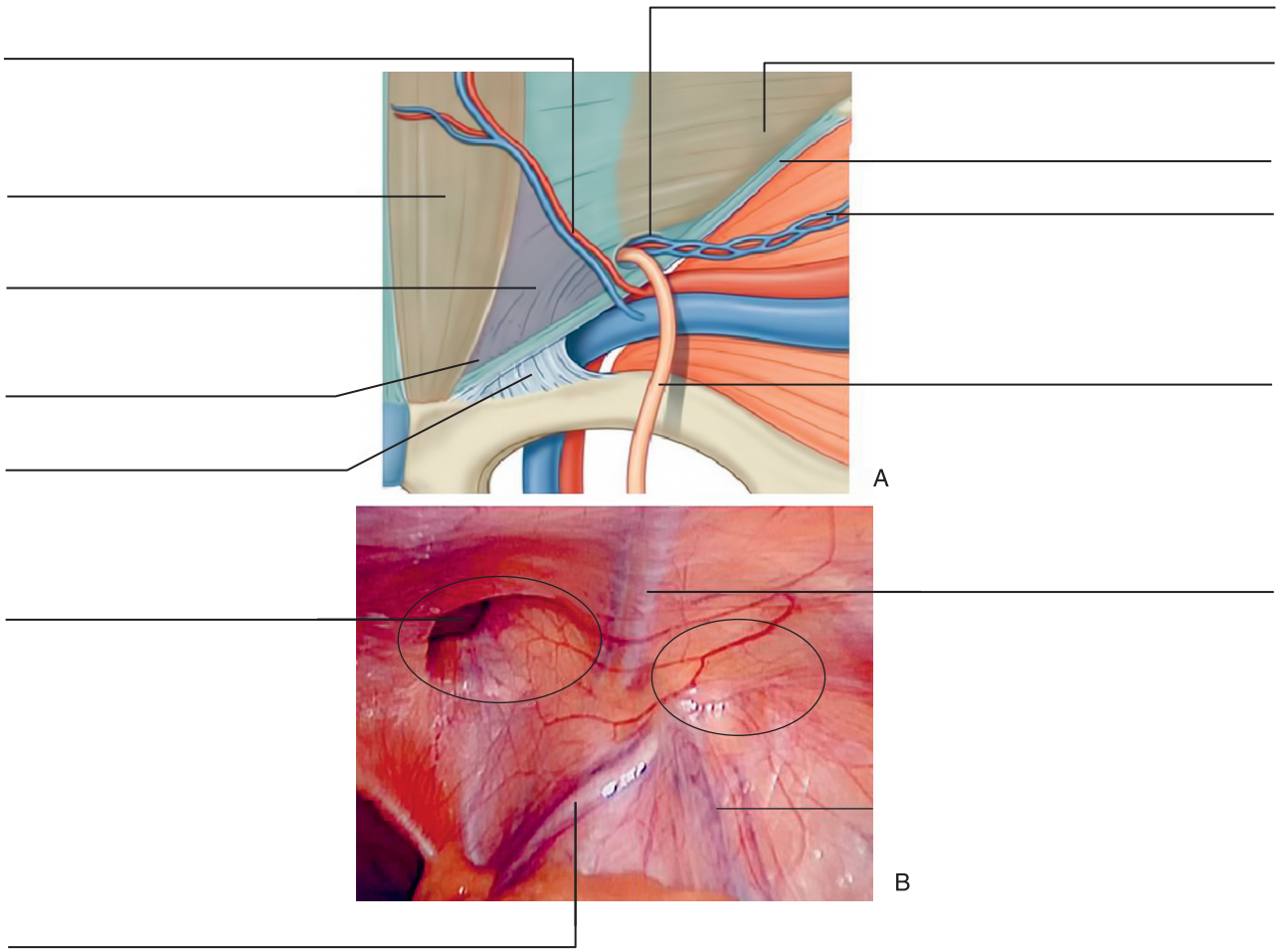

Fig. 14.9. Inside view of the anterolateral wall of the abdomen, a — scheme, b — laparoscopy view

In Fig. 14.9 A, write the anatomical structures. Highlight the Hesselbach's triangle. Which of the inguinal fossa corresponds to it? _____

_____

What hernia is shown in Fig. 16.9 B? _____

_____